Count money – pounds (notes and coins)

1

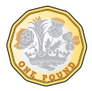

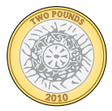

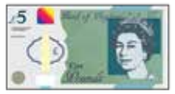

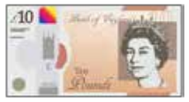

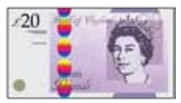

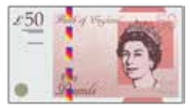

Match each coin or note to its value.

£5
£1
£50
£20
£10
£2

2 How much money is there?

a) 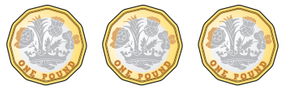 £ ☐

b) 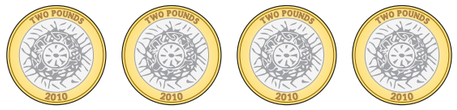 £ ☐

c) 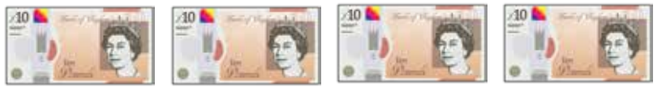 £ ☐

d) 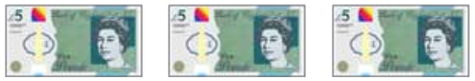 £ ☐

e) 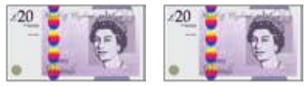 £ ☐

3 How much money is there?

a) 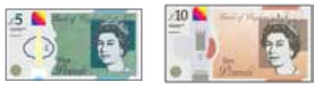 £ ☐

b) 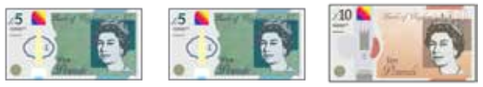 £ ☐

c) 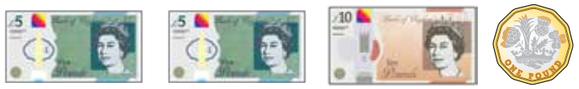 £ ☐

© White Rose Maths 2022

4 Complete the bar models.

a)

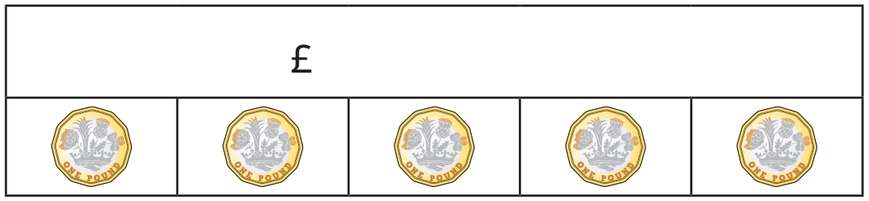

b)

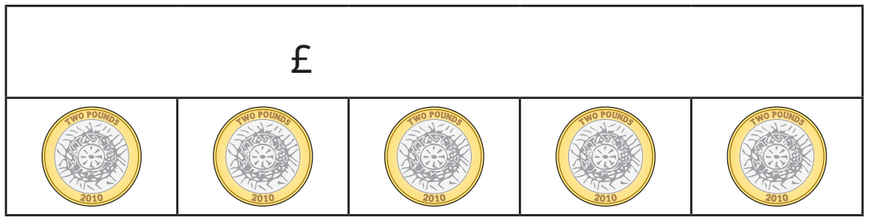

c)

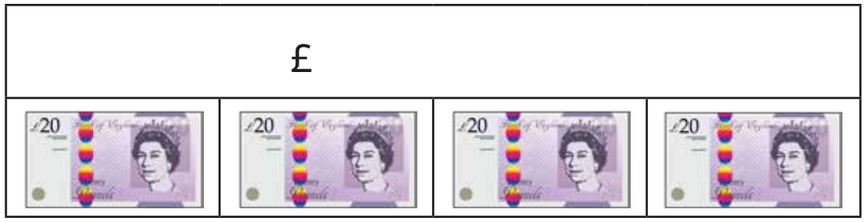

5 Write <, > or = to compare the money.

a)

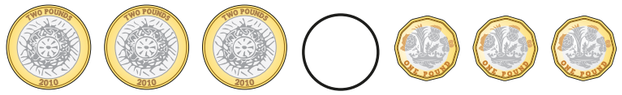

b)

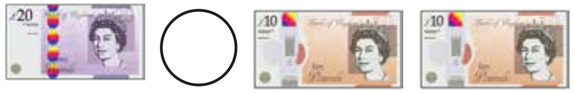

c)

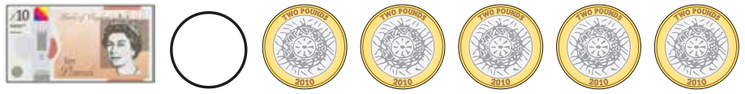

6 Sam has this money.

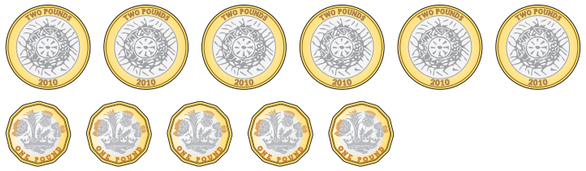

Ron has this money.

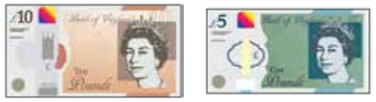

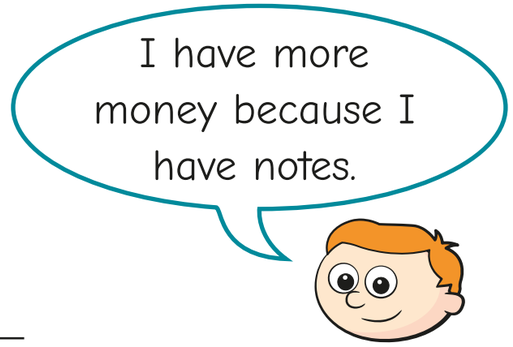

Is Ron correct? _____

How do you know?

7

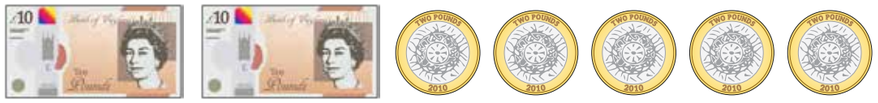

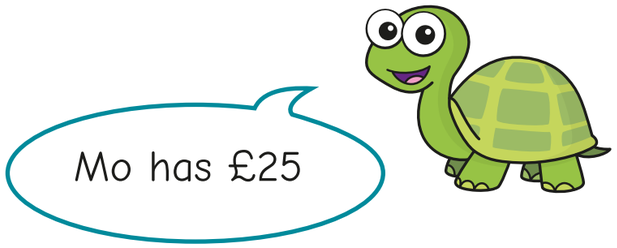

Mo has this money.

Do you agree with Tiny? _____

Talk about it with a partner.

© White Rose Maths 2022